7th Grade Pre-Algebra Name_____

Study Guide for Test 6 - 2D Figures

Date_____

Name the relationship: complementary, supplementary, vertical, adjacent, alternate interior, corresponding, or alternate exterior.

1)

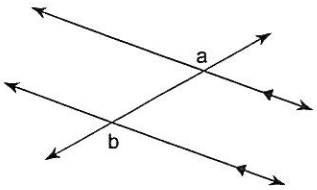

2)

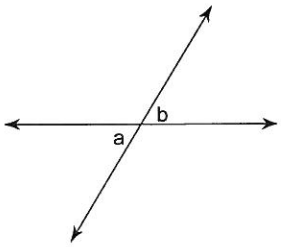

3)

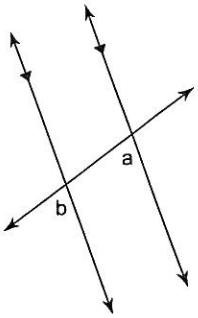

4)

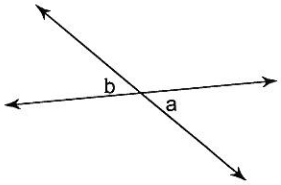

5)

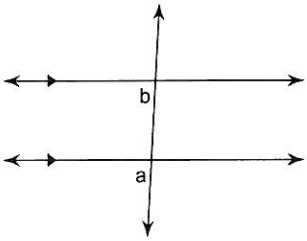

6)

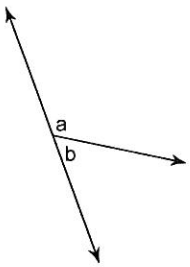

7)

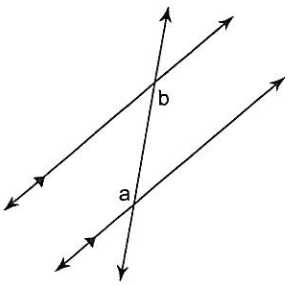

8)

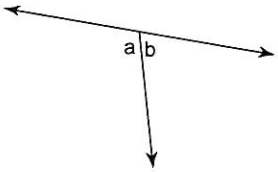

9)

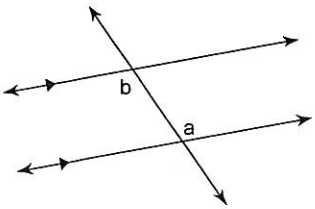

10)

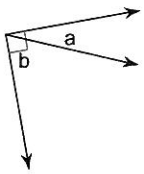

11)

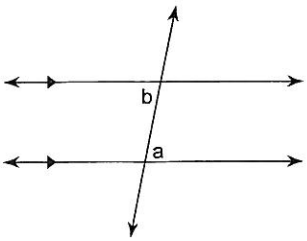

12)

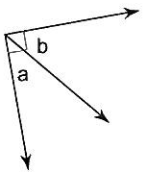

13)

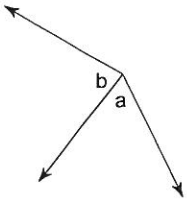

14)

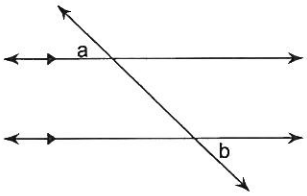

15)

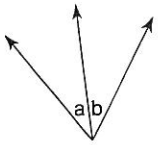

16)

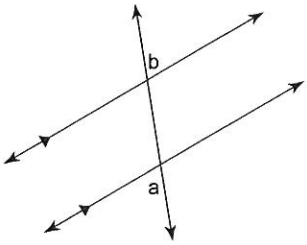

17)

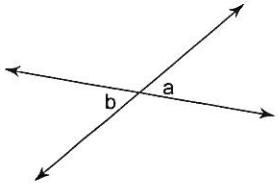

18)

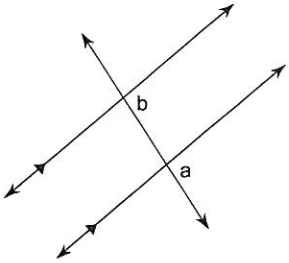

19)

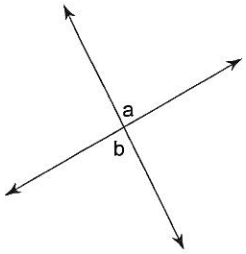

20)

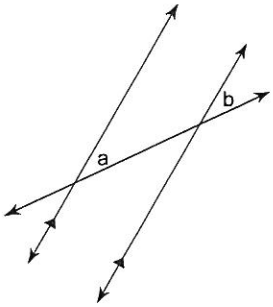

Find the measure of angle b.

21)

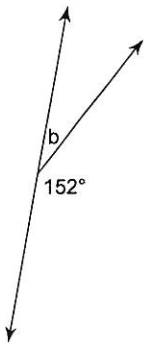

22)

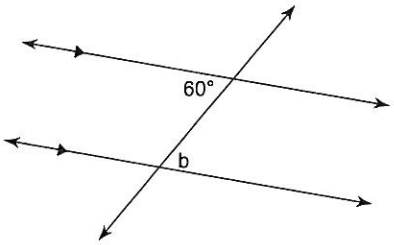

23)

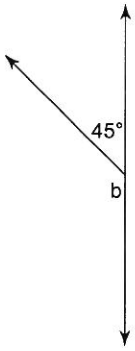

24)

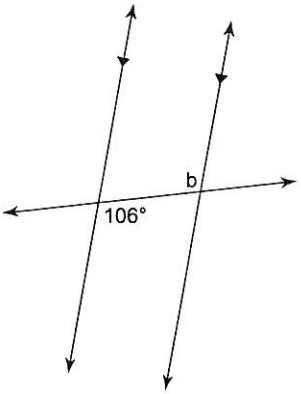

25)

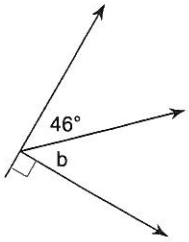

26)

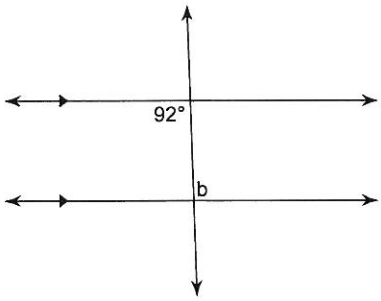

27)

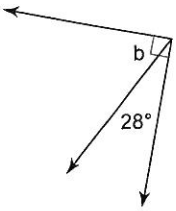

28)

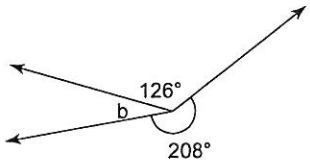

29)

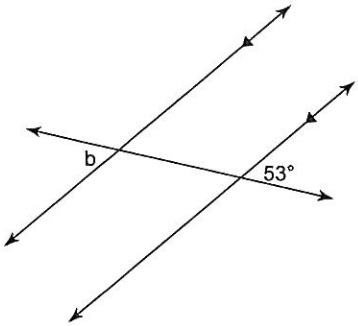

30)

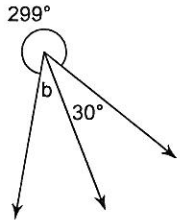

31)

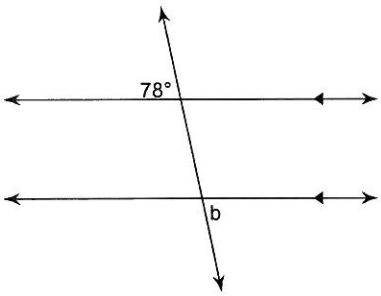

32)

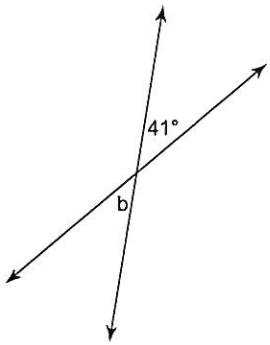

33)

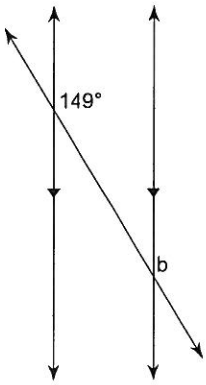

34)

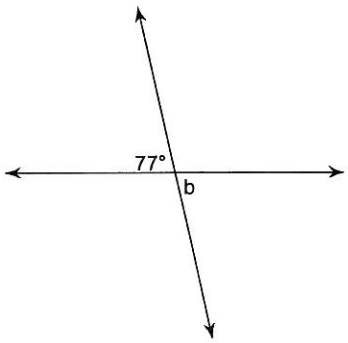

35)

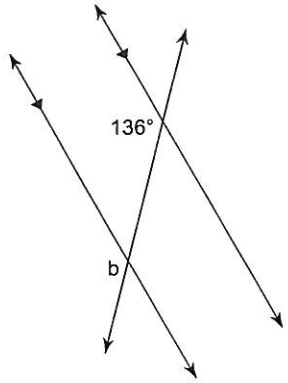

36)

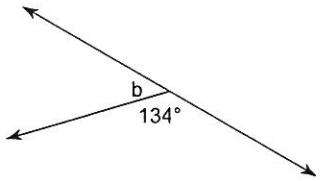

37)

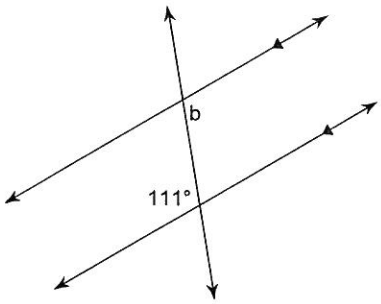

38)

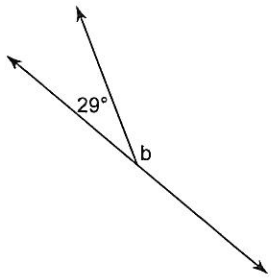

39)

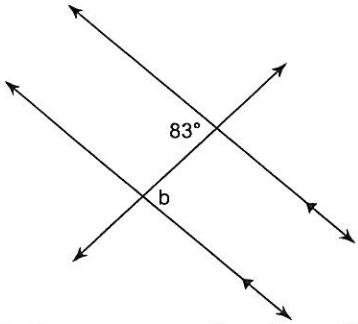

40)

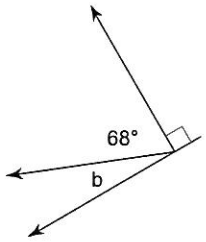

Find the measure of each angle to the nearest degree.

41)

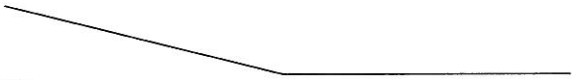

42)

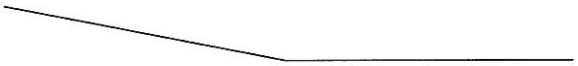

43)

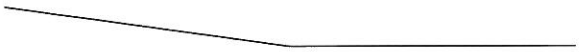

44)

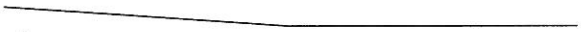

45)

46)

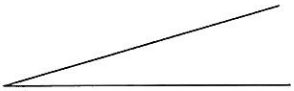

47)

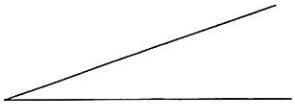

48)

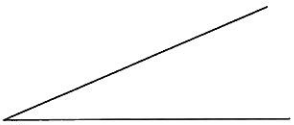

49)

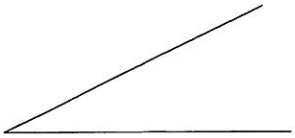

50)

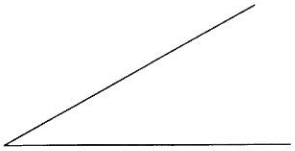

51)

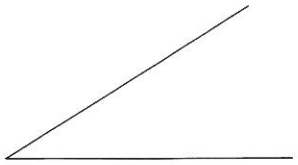

52)

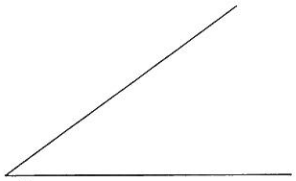

53)

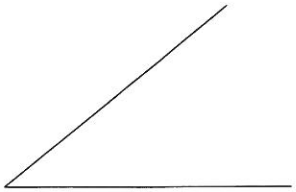

54)

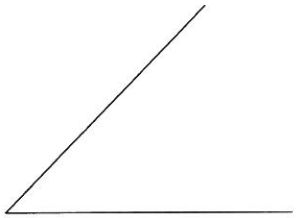

55)

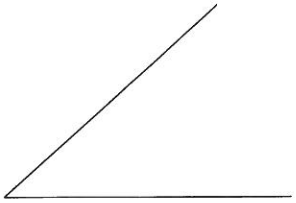

56)

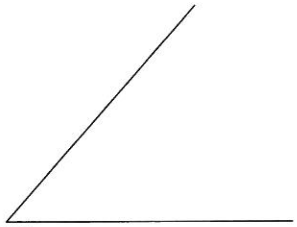

57)

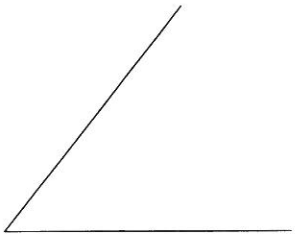

58)

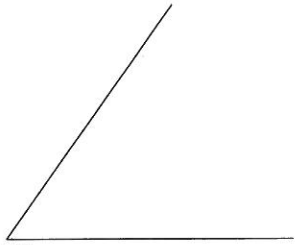

59)

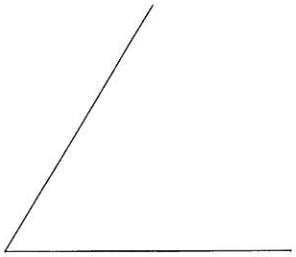

60)

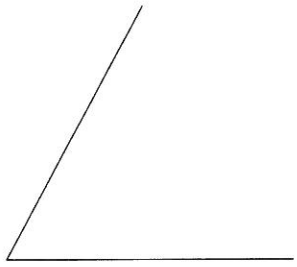

Draw an angle with the given measurement.

61) 100°

62) 104°

63) 107°

64) 110°

65) 114°

66) 117°

67) 120°

68) 123°

69) 127°

70) 130°

71) 133°

72) 136°

73) 140°

74) 143°

75) 146°

76) 149°

77) 153°

78) 156°

79) 159°

80) 163°

Classify each triangle by its angles and sides.

81)

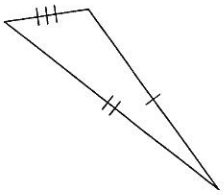

82)

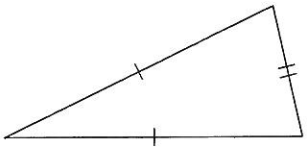

83)

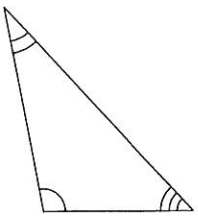

84)

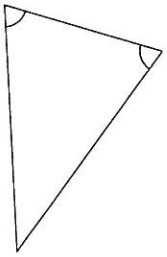

85)

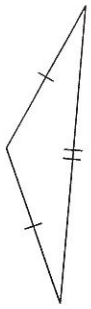

86)

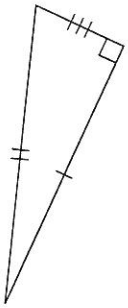

87)

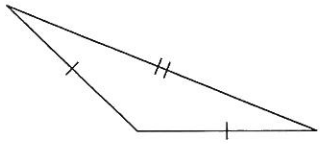

88)

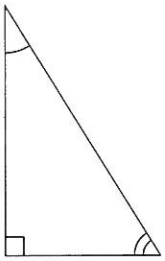

89)

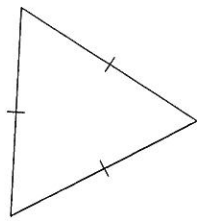

90)

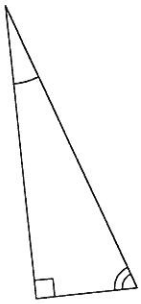

91)

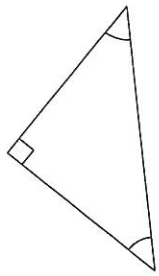

92)

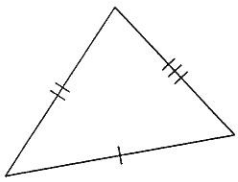

93)

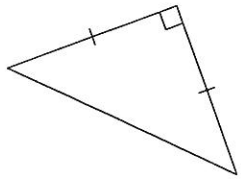

94)

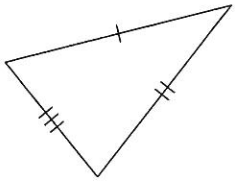

95)

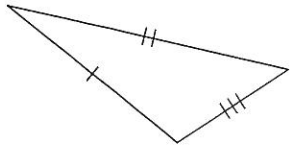

96)

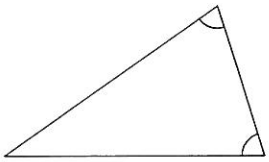

97)

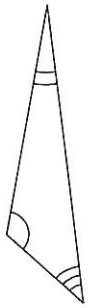

98)

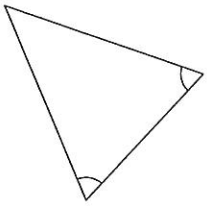

99)

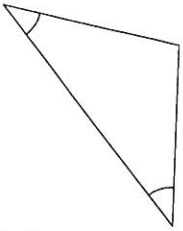

100)

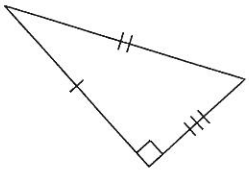

Find the measure of angle b.

101)

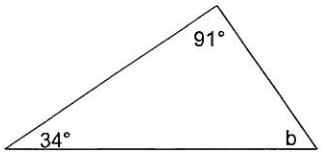

102)

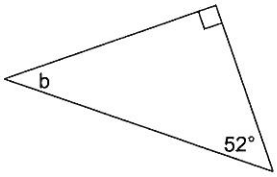

103)

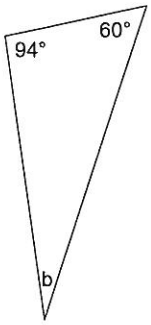

104)

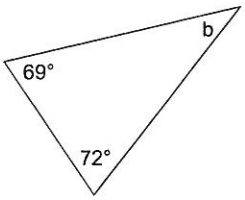

105)

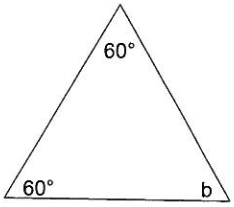

106)

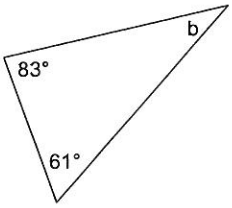

107)

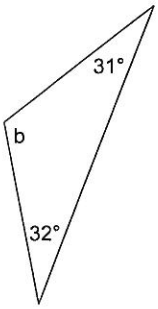

108)

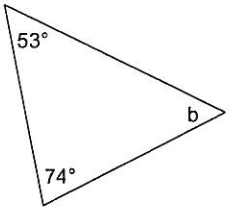

109)

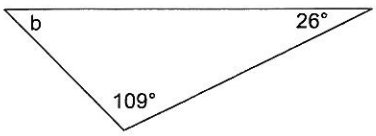

110)

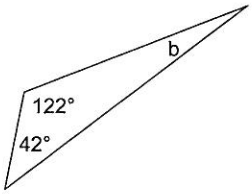

111)

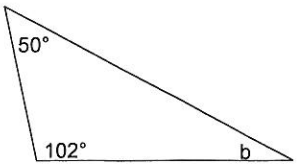

112)

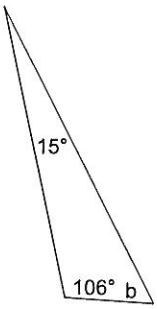

113)

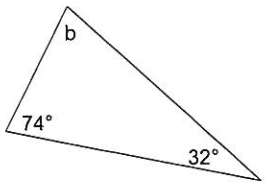

114)

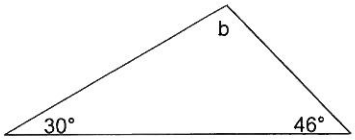

115)

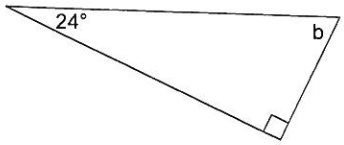

116)

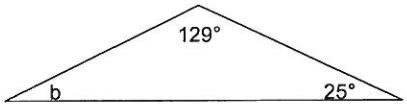

117)

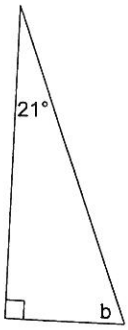

118)

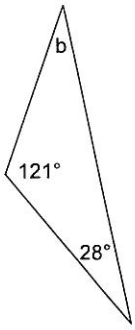

119)

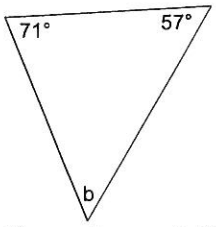

120)

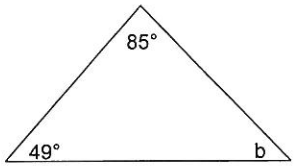

Classify each quadrilateral with the name that best describes it.

121)

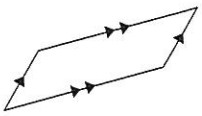

122)

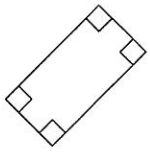

123)

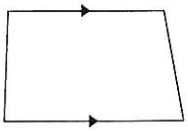

124)

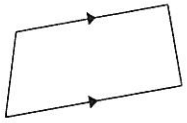

125)

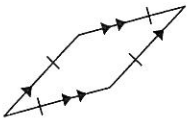

126)

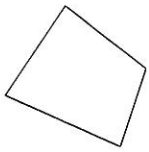

127)

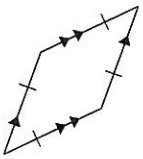

128)

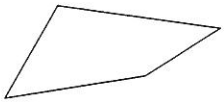

129)

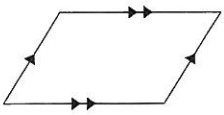

130)

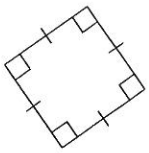

131)

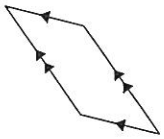

132)

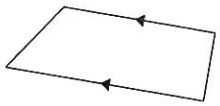

133)

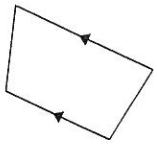

134)

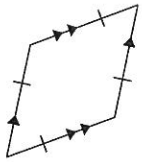

135)

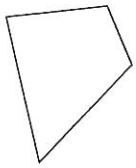

136)

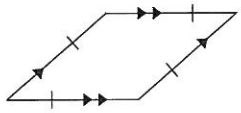

137)

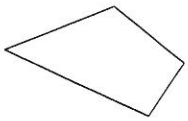

138)

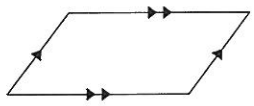

139)

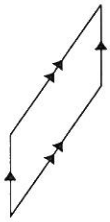

140)

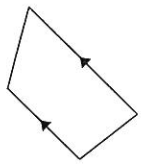

Find the measure of angle b.

141)

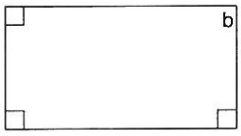

142)

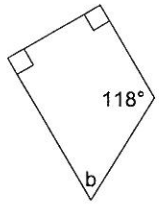

143)

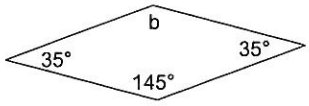

144)

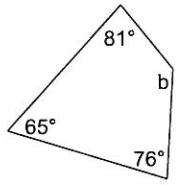

145)

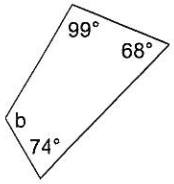

146)

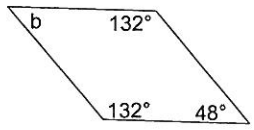

147)

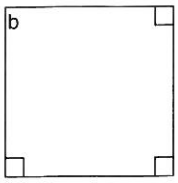

148)

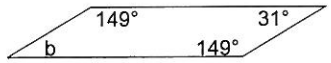

149)

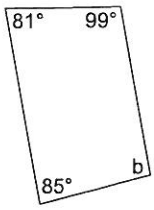

150)

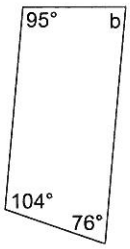

151)

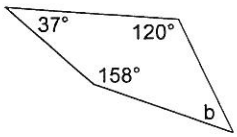

152)

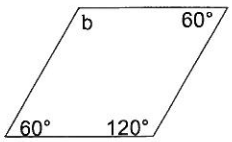

153)

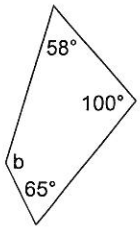

154)

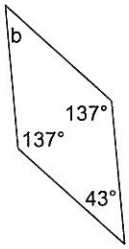

155)

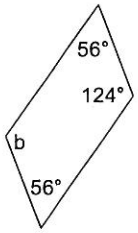

156)

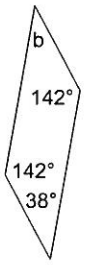

157)

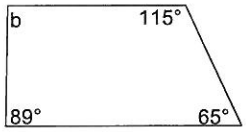

158)

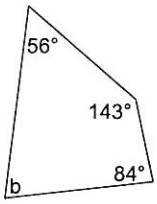

159)

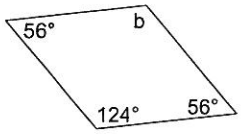

160)

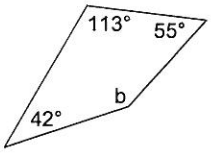

Graph the image of the figure using the transformation given.

161)

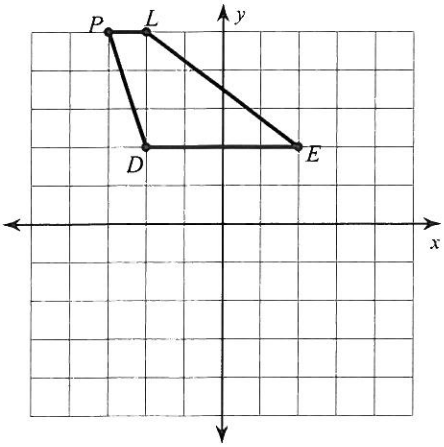

rotation 180° about the origin

162)

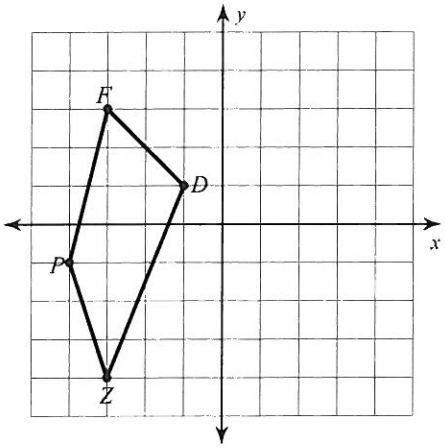

translation: 3 units right and 1 unit down

163)

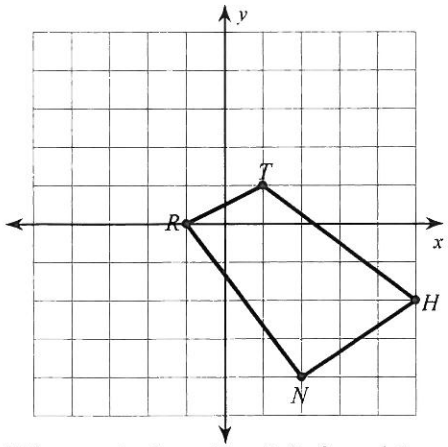

reflection across $x = 1$

164)

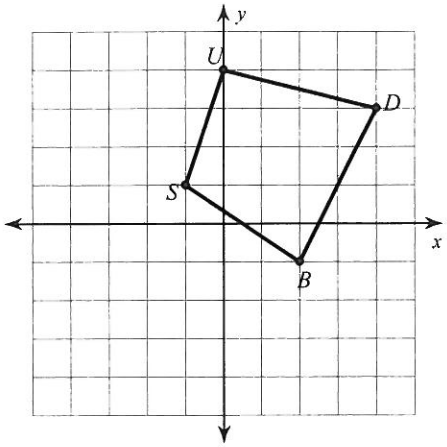

rotation 180° about the origin

165)

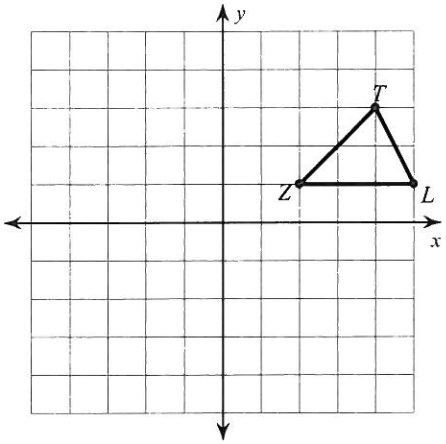

translation: 1 unit left and 1 unit down

166)

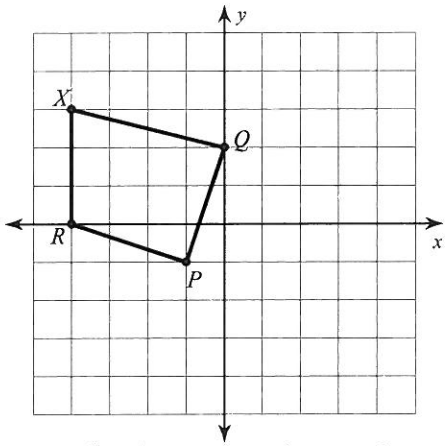

reflection across $x = -1$

167)

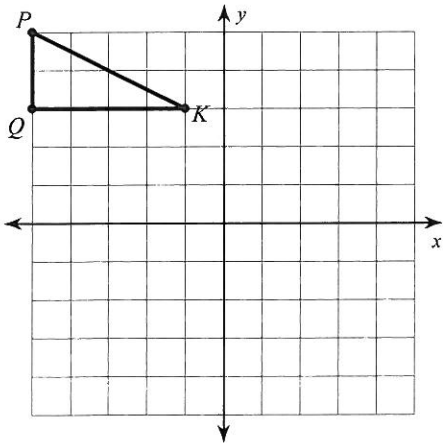

reflection across $x = -3$

168)

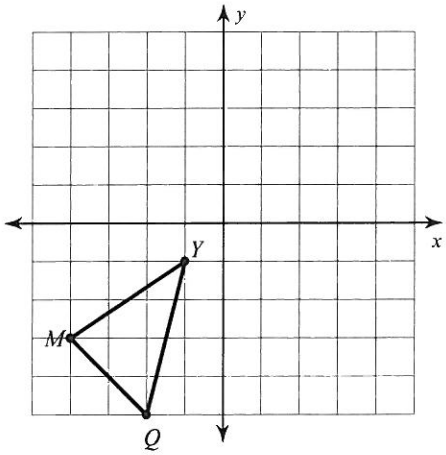

reflection across the x-axis

169)

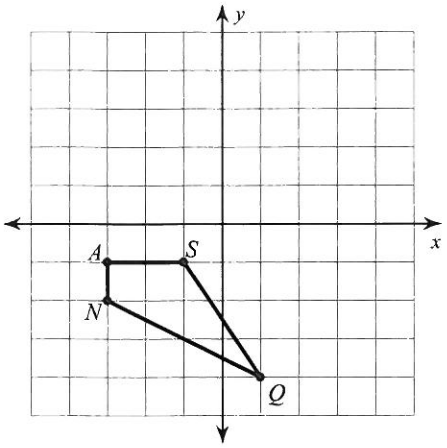

rotation 90° clockwise about the origin

170)

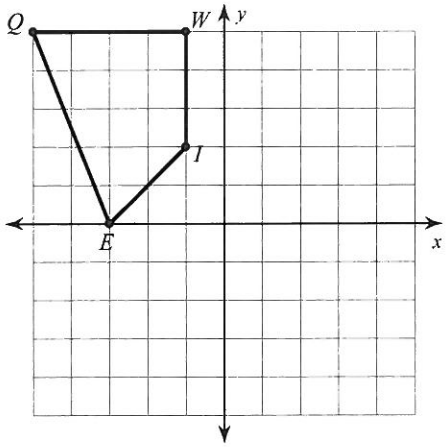

rotation 90° counterclockwise about the origin

171)

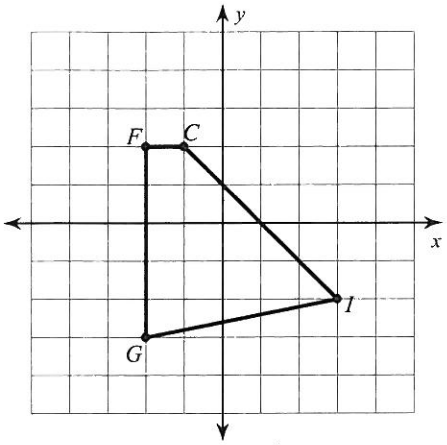

rotation 90° clockwise about the origin

172)

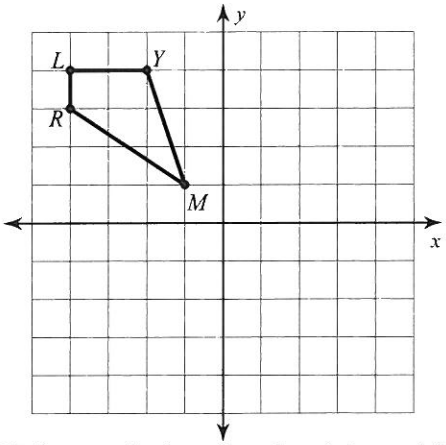

rotation 180° about the origin

173)

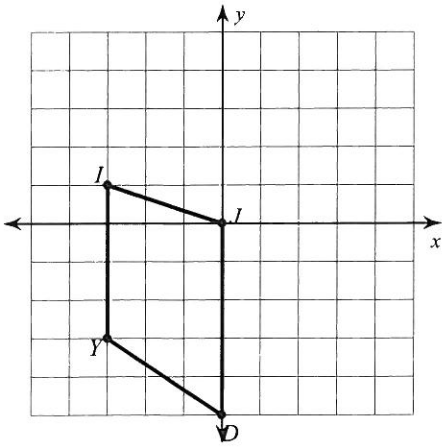

translation: 4 units up

174)

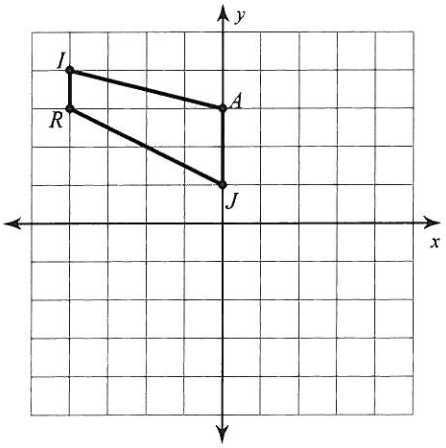

translation: 2 units right and 3 units down

175)

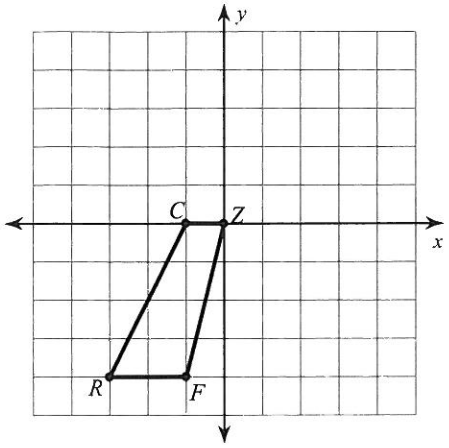

rotation 180° about the origin

176)

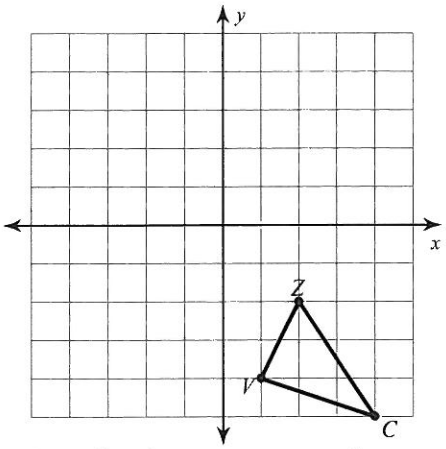

rotation 90° counterclockwise about the origin

177)

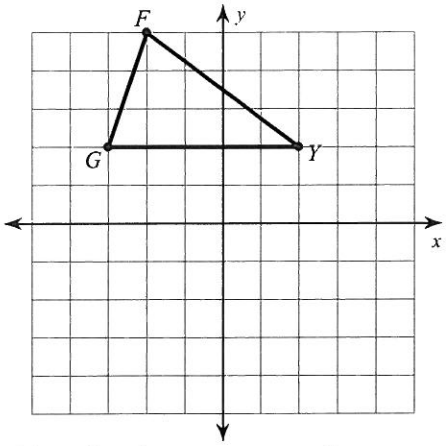

reflection across $x = 1$

178)

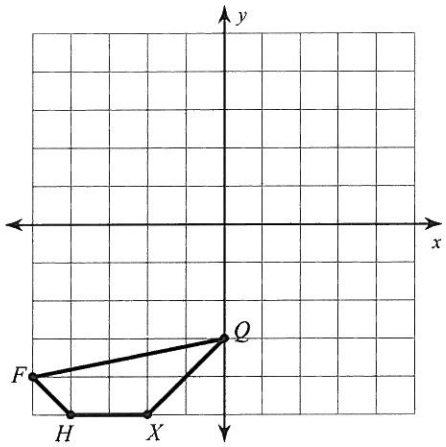

reflection across $x = -2$

179)

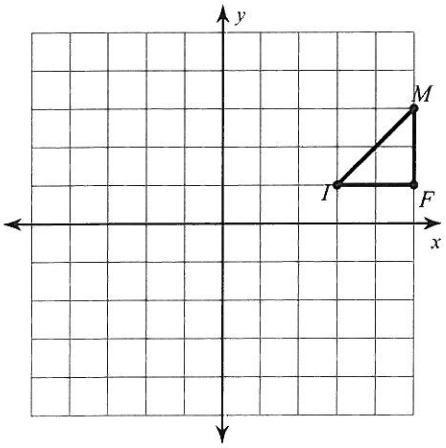

reflection across $y = 3$

180)

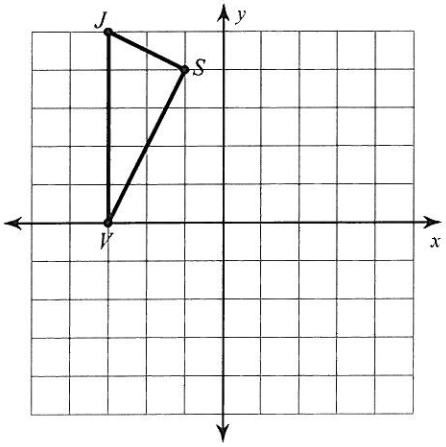

reflection across the x-axis

Find the area of each.

181)

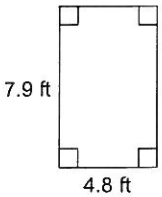

182)

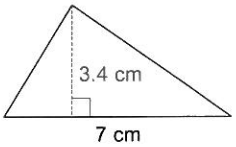

183)

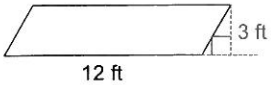

184)

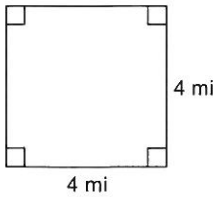

185)

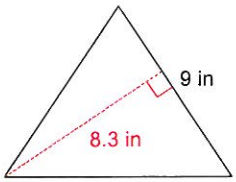

186)

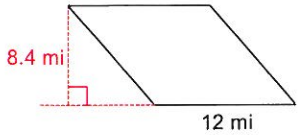

187)

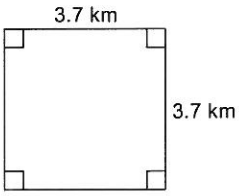

188)

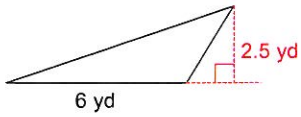

189)

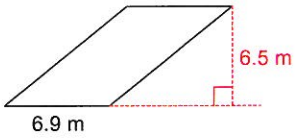

190)

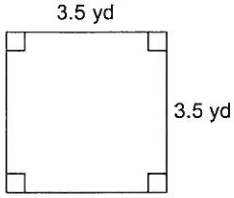

191)

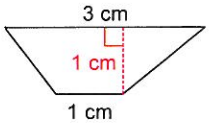

192)

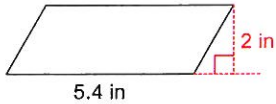

193)

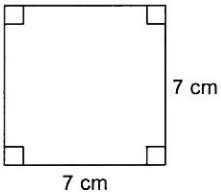

194)

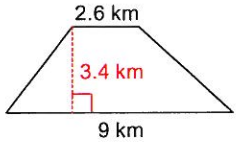

195)

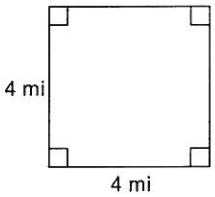

196)

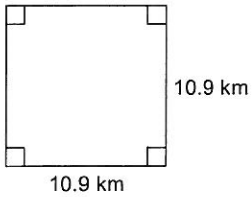

197)

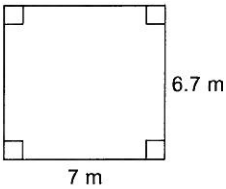

198)

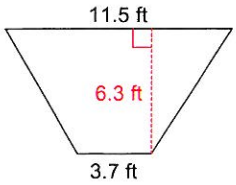

199)

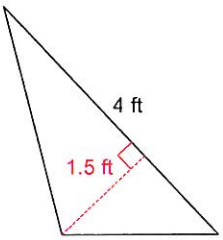

200)

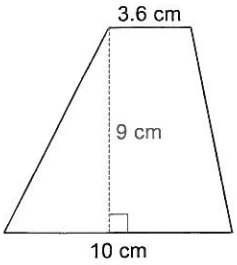

Find the circumference of each circle. Round your answer to the nearest hundreth.

201)

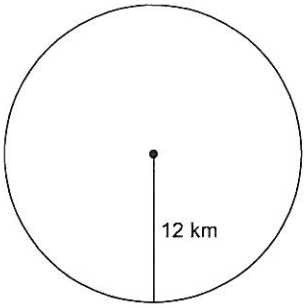

202)

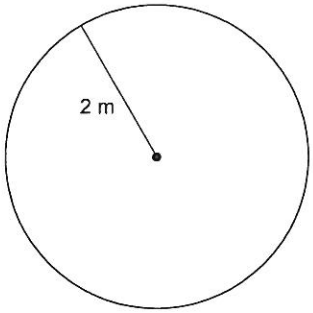

203)

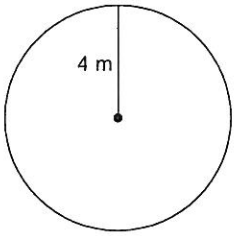

204)

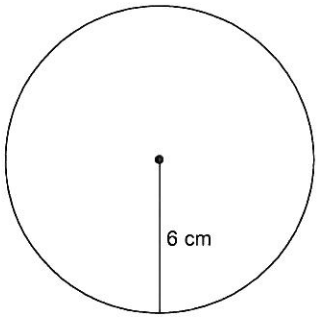

205)

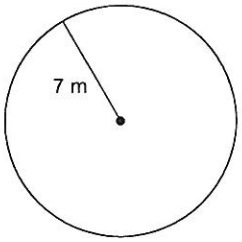

206)

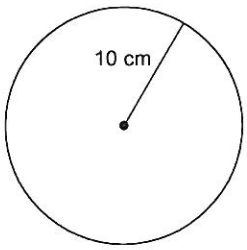

207)

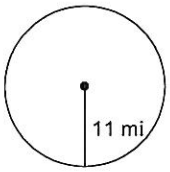

208)

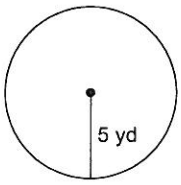

209)

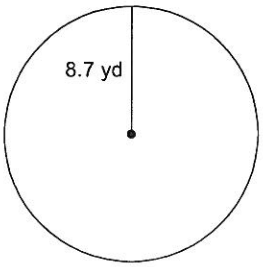

210)

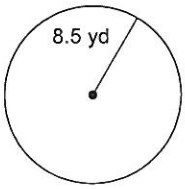

211)

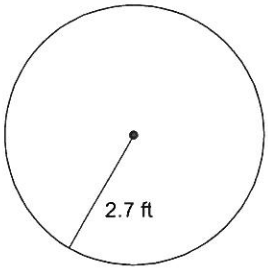

212)

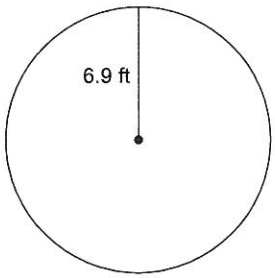

213)

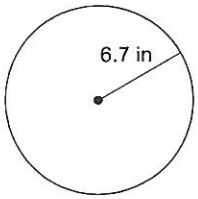

214)

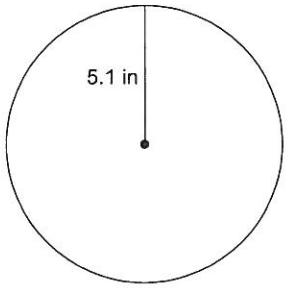

215)

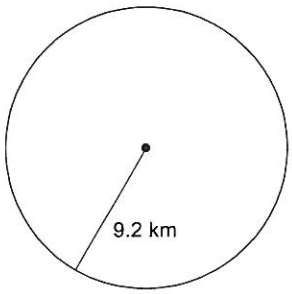

216)

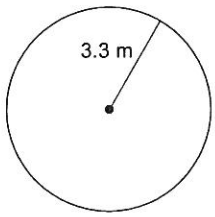

217)

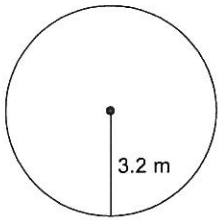

218)

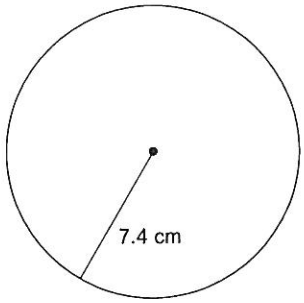

219)

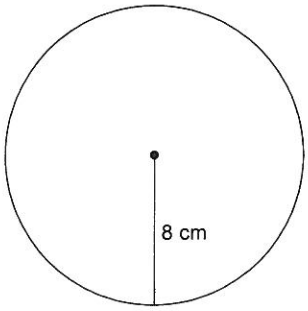

220)

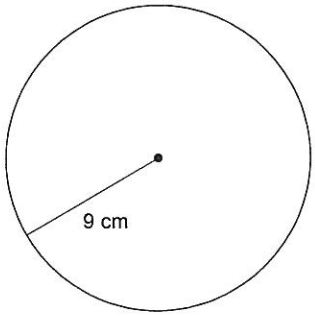

221)

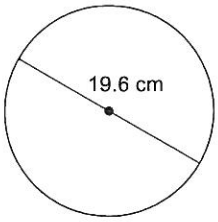

222)

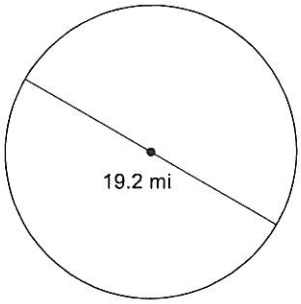

223)

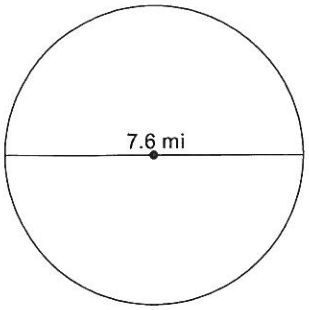

224)

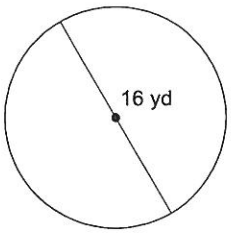

225)

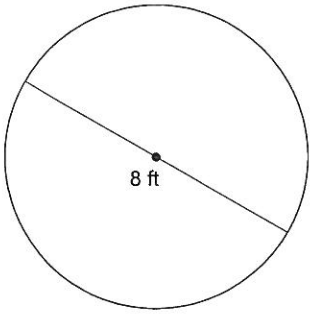

226)

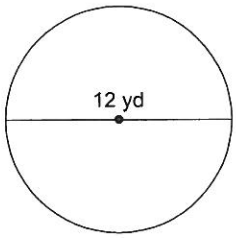

227)

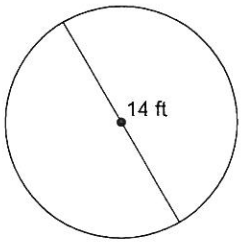

228)

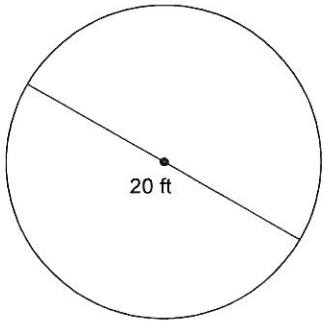

229)

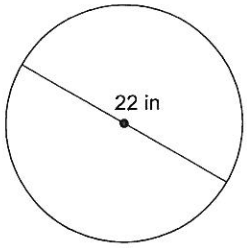

230)

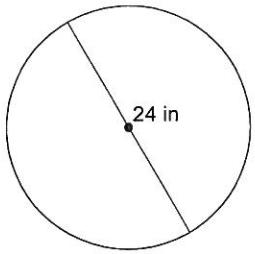

231)

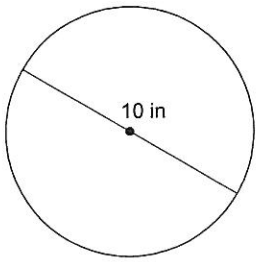

232)

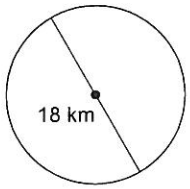

233)

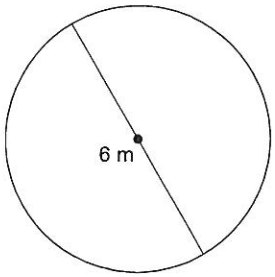

234)

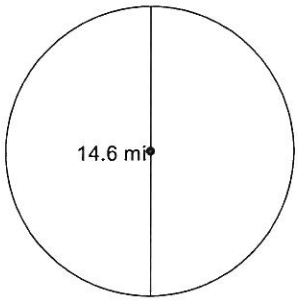

235)

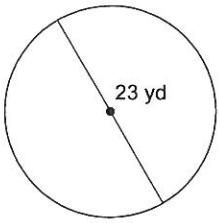

236)

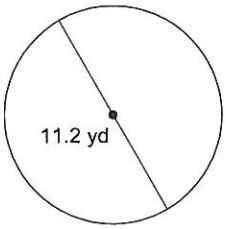

237)

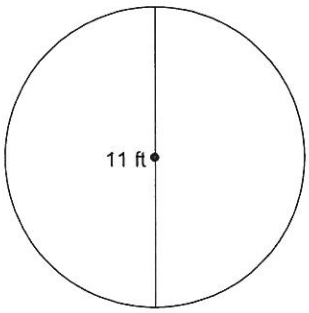

238)

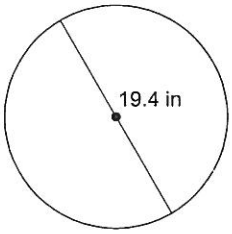

239)

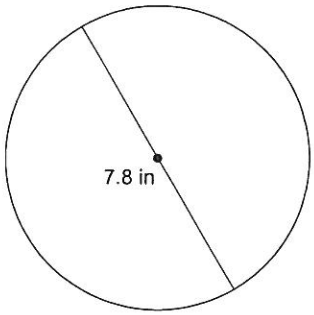

240)

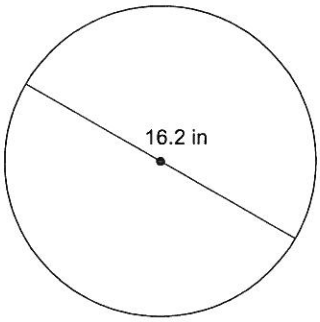

Find the area of each. Round your answer to the nearest hundreth.

241)

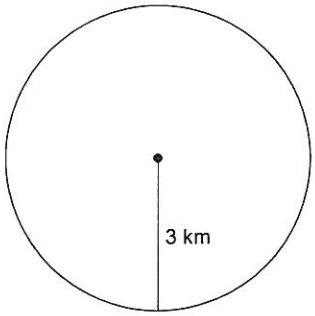

242)

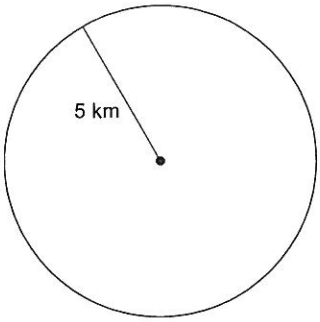

243)

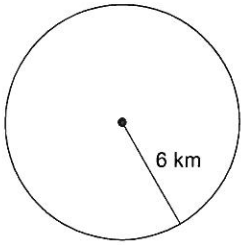

244)

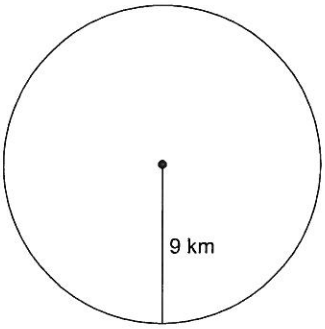

245)

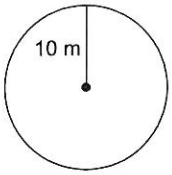

246)

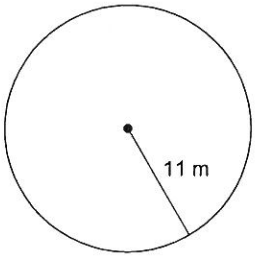

247)

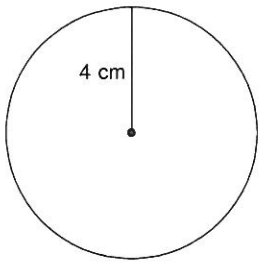

248)

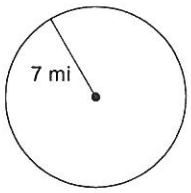

249)

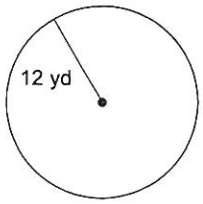

250)

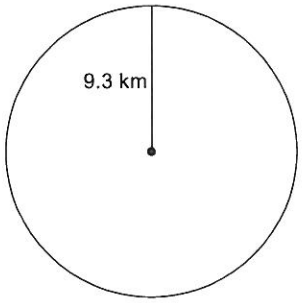

251)

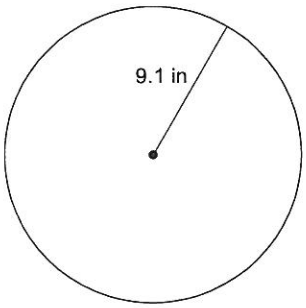

252)

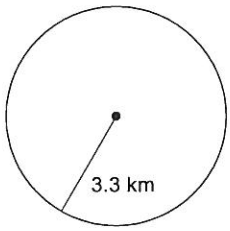

253)

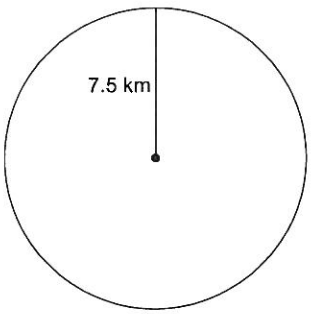

254)

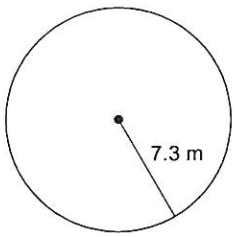

255)

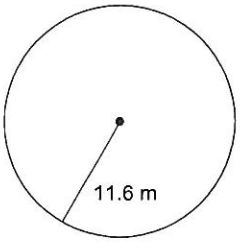

256)

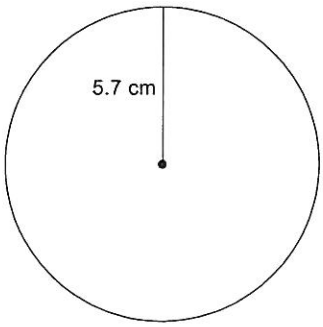

257)

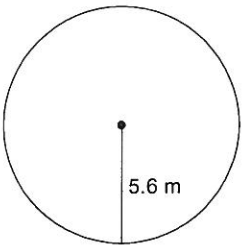

258)

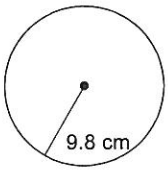

259)

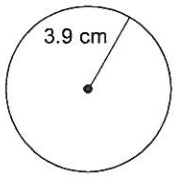

260)

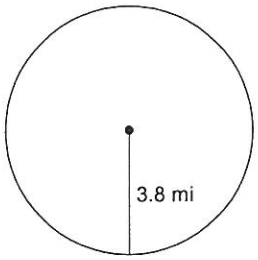

261)

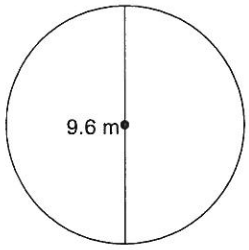

262)

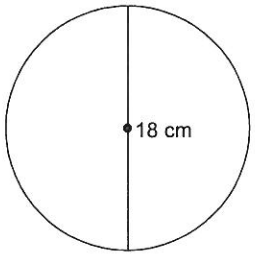

263)

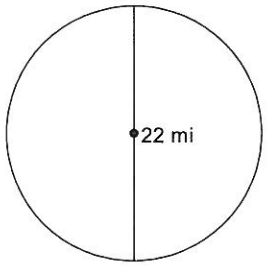

264)

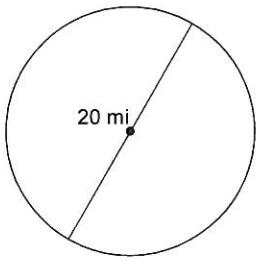

265)

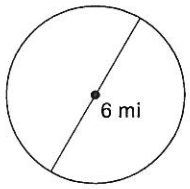

266)

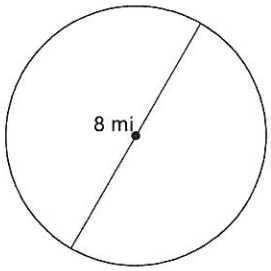

267)

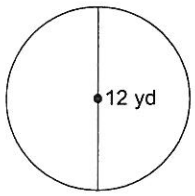

268)

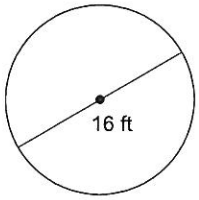

269)

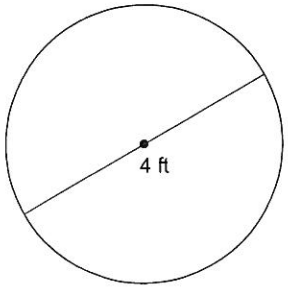

270)

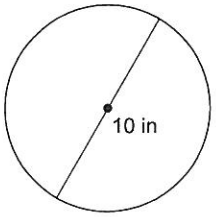

271)

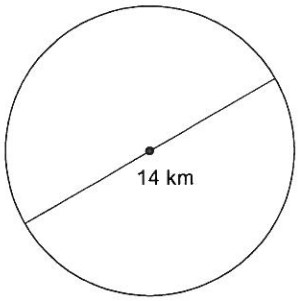

272)

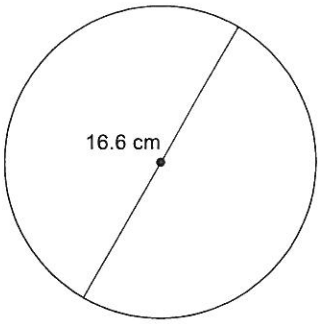

273)

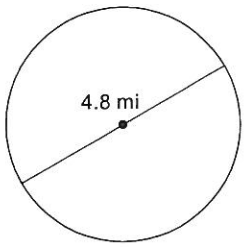

274)

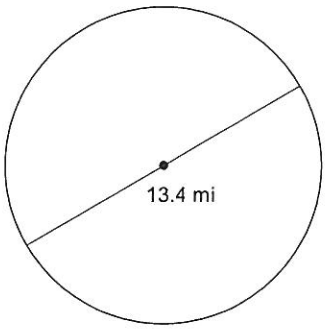

275)

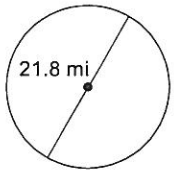

276)

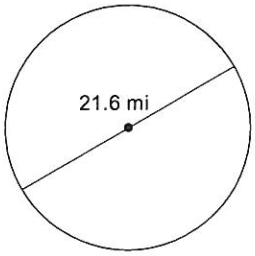

277)

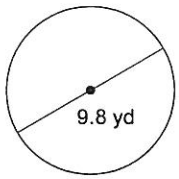

278)

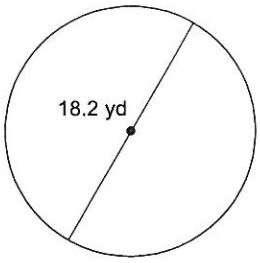

279)

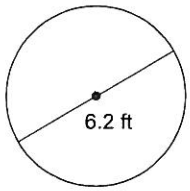

280)

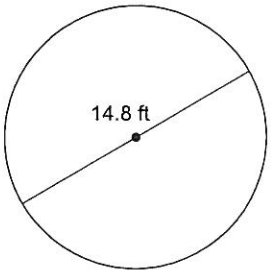

Answers to Study Guide for Test 6 - 2D Figures

1) alternate exterior
2) vertical
3) corresponding
4) vertical
5) corresponding
6) supplementary
7) alternate interior
8) supplementary
9) alternate interior
10) complementary
11) alternate interior
12) complementary
13) adjacent
14) alternate exterior
15) adjacent
16) alternate exterior
17) vertical
18) corresponding
19) vertical
20) corresponding
21) 28°
22) 60°
23) 135°
24) 106°
25) 44°
26) 92°
27) 62°
28) 26°
29) 53°
30) 31°
31) 78°
32) 41°
33) 149°
34) 77°
35) 136°
36) 46°
37) 111°
38) 151°
39) 83°
40) 22°
41) 166°
42) 169°
43) 172°
44) 176°
45) 179°
46) 16°
47) 19°
48) 23°
49) 26°
50) 29°
51) 32°
52) 36°
53) 39°
54) 46°
55) 42°
56) 49°
57) 52°
58) 55°
59) 59°
60) 62°

61) 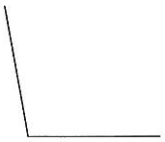
62) 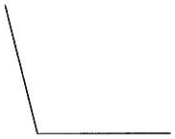
63) 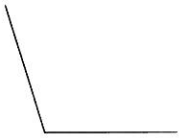
64) 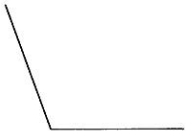

65) 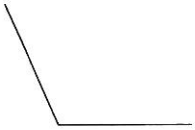
66) 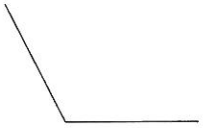
67) 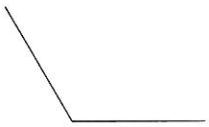
68) 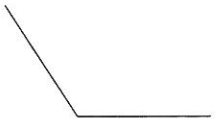

69) 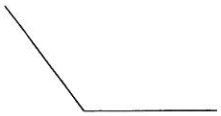
70) 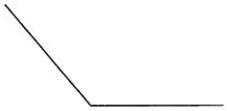
71) 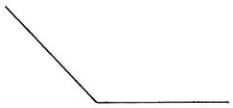
72) 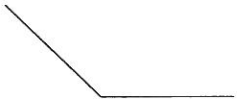

73) 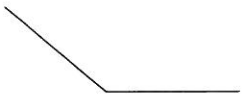
74) 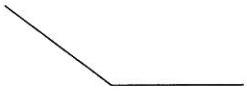
75) 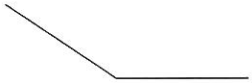
76) 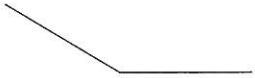

77) 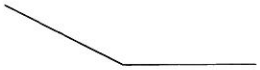
78) 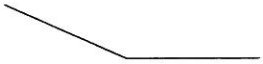
79) 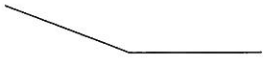

80) 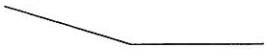
81) obtuse scalene
82) acute isosceles

83) obtuse scalene
84) acute isosceles
85) obtuse isosceles
86) right scalene
87) obtuse isosceles
88) right scalene
89) equilateral
90) right scalene
91) right isosceles
92) acute scalene
93) right isosceles
94) acute scalene
95) obtuse scalene
96) acute isosceles
97) obtuse scalene
98) acute isosceles
99) obtuse isosceles
100) right scalene
101) 55°
102) 38°
103) 26°
104) 39°
105) 60°
106) 36°
107) 117°
108) 53°
109) 45°
110) 16°
111) 28°
112) 59°
113) 74°
114) 104°
115) 66°
116) 26°
117) 69°
118) 31°
119) 52°
120) 46°
121) Parallelogram
122) Rectangle
123) Trapezoid
124) Trapezoid
125) Rhombus
126) Quadrilateral
127) Rhombus
128) Quadrilateral
129) Parallelogram
130) Square
131) Parallelogram
132) Trapezoid
133) Trapezoid
134) Rhombus
135) Quadrilateral
136) Rhombus
137) Quadrilateral
138) Parallelogram
139) Parallelogram
140) Trapezoid
141) 90°
142) 62°

143) 145°
144) 138°
145) 119°
146) 48°
147) 90°
148) 31°
149) 95°
150) 85°
151) 45°
152) 120°
153) 137°
154) 43°
155) 124°
156) 38°
157) 91°
158) 77°
159) 124°
160) 150°

161)

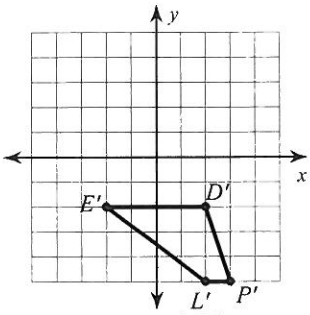

162)

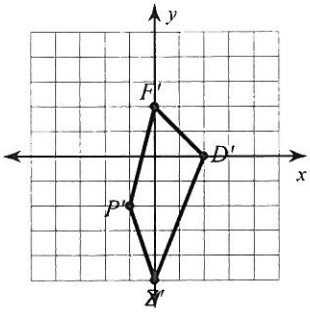

163)

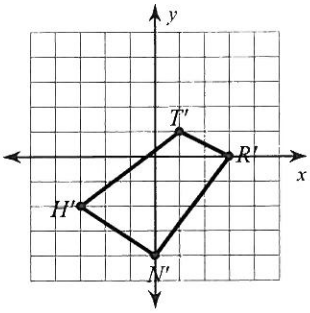

164)

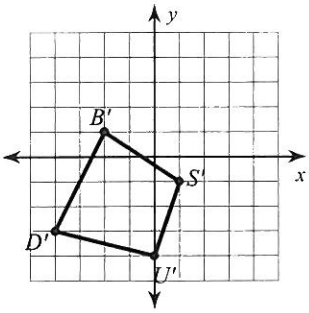

165)

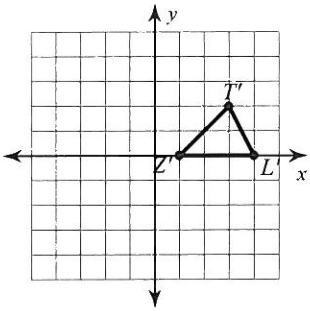

166)

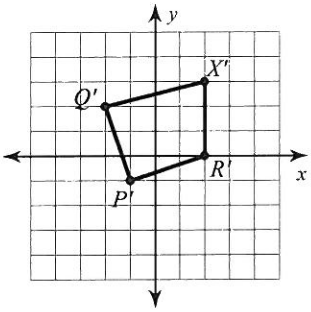

167)

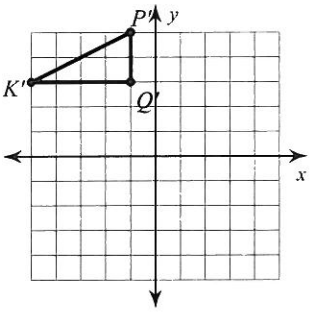

168)

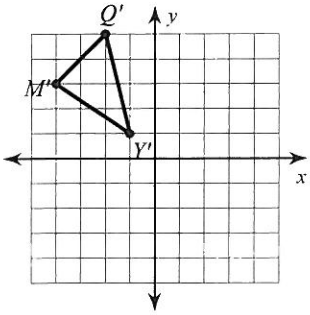

169)

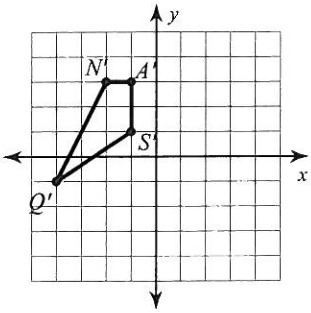

170)

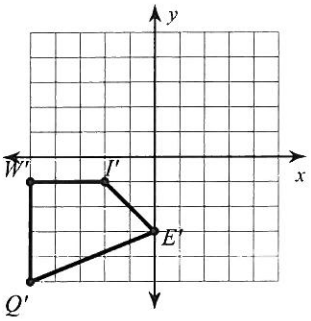

171)

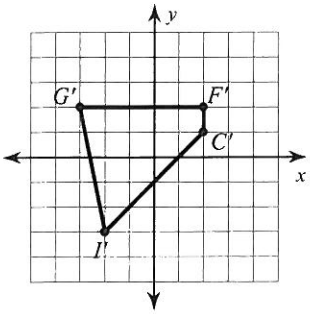

172)

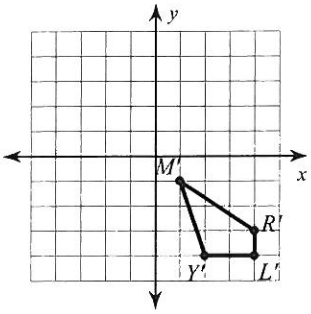

173)

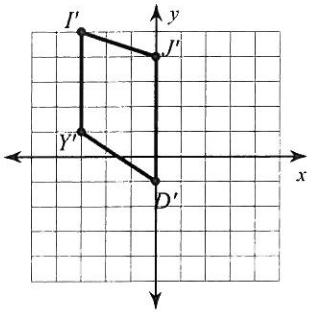

174)

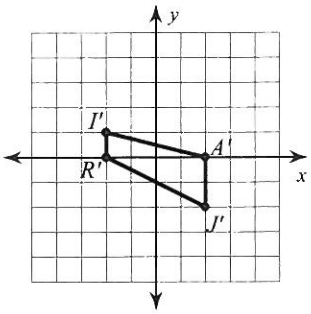

175)

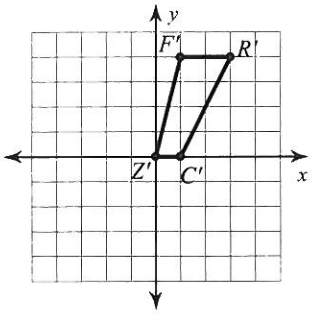

176)

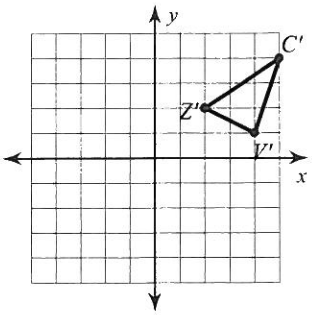

177)

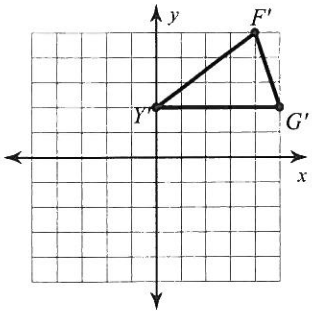

178)

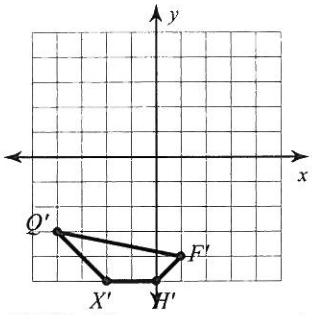

179)

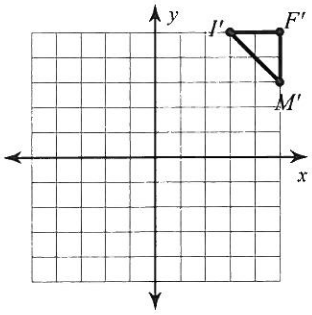

180)

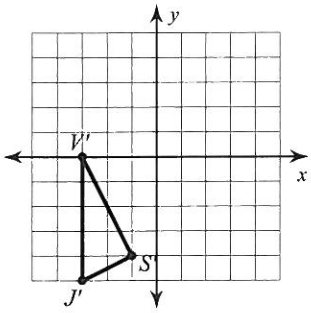

181) 37.92 ft²

182) 11.9 cm²

183) 36 ft²
184) 16 mi²
185) 37.35 in²
186) 100.8 mi²
187) 13.69 km²
188) 7.5 yd²
189) 44.85 m²
190) 12.25 yd²
191) 2 cm²
192) 10.8 in²
193) 49 cm²
194) 19.72 km²
195) 16 mi²
196) 118.81 km²
197) 46.9 m²
198) 47.88 ft²
199) 3 ft²
200) 61.2 cm²
201) 75.36 km
202) 12.56 m
203) 25.12 m
204) 37.68 cm
205) 43.96 m
206) 62.80 cm
207) 69.08 mi
208) 31.40 yd
209) 54.64 yd
210) 53.38 yd
211) 16.96 ft
212) 43.33 ft
213) 42.08 in
214) 32.03 in
215) 57.78 km
216) 20.72 m
217) 20.10 m
218) 46.47 cm
219) 50.24 cm
220) 56.52 cm
221) 61.54 cm
222) 60.29 mi
223) 23.86 mi
224) 50.24 yd
225) 25.12 ft
226) 37.68 yd
227) 43.96 ft
228) 62.80 ft
229) 69.08 in
230) 75.36 in
231) 31.40 in
232) 56.52 km
233) 18.84 m
234) 45.84 mi
235) 75.22 yd
236) 35.17 yd
237) 34.54 ft
238) 60.92 in
239) 24.49 in
240) 50.87 in
241) 28.26 km²
242) 78.50 km²
243) 113.04 km²
244) 254.34 km²
245) 314.00 m²
246) 379.94 m²
247) 50.24 cm²
248) 153.86 mi²
249) 452.16 yd²
250) 271.58 km²
251) 260.02 in²
252) 34.19 km²
253) 176.63 km²
254) 167.33 m²
255) 422.52 m²
256) 102.02 cm²
257) 98.47 m²
258) 301.57 cm²
259) 47.76 cm²
260) 45.34 mi²
261) 72.35 m²
262) 254.34 cm²
263) 379.94 mi²
264) 314.00 mi²
265) 28.26 mi²
266) 50.24 mi²
267) 113.04 yd²
268) 200.96 ft²
269) 12.56 ft²
270) 78.50 in²
271) 153.86 km²
272) 216.31 cm²
273) 18.09 mi²
274) 140.95 mi²
275) 373.06 mi²
276) 366.25 mi²
277) 75.39 yd²
278) 260.02 yd²

279) 30.18 ft^2 280) 171.95 ft^2